Telling time - quarter hours

Grade 2 Time Worksheet

Write the time below each clock.

1.

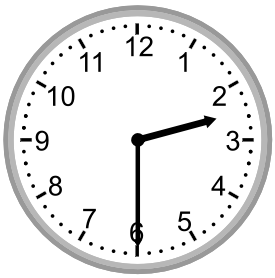

2.

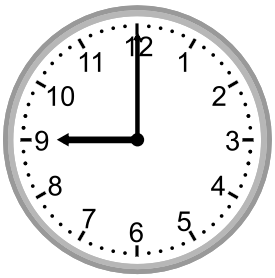

3.

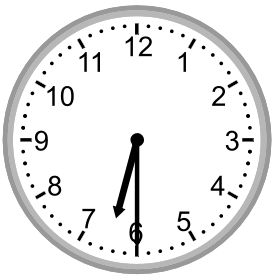

4.

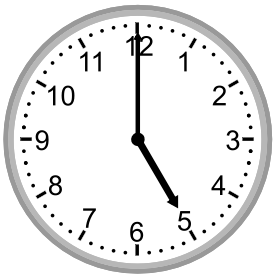

5.

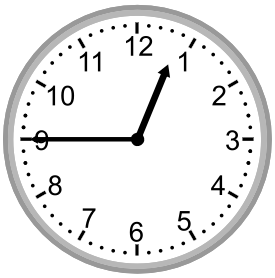

6.

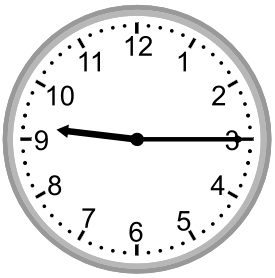

7.

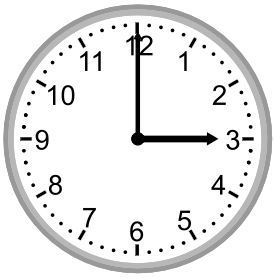

8.

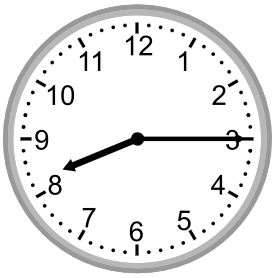

9.

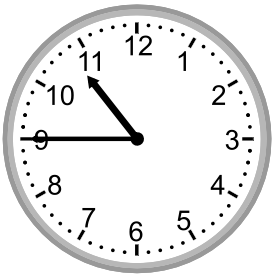

© www.k5learning.com

Telling time - quarter hours

Grade 2 Time Worksheet

Write the time below each clock.

1.

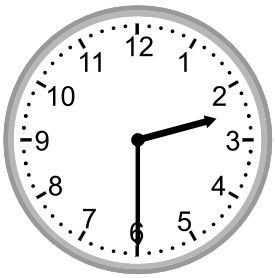

2:30

2.

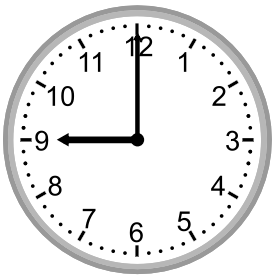

9:00

3.

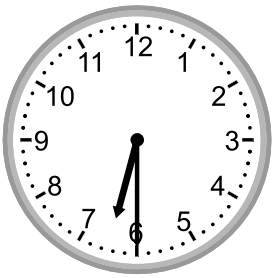

6:30

4.

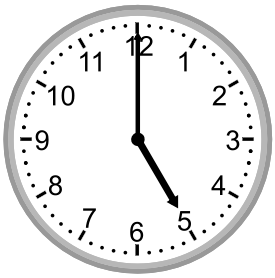

5:00

5.

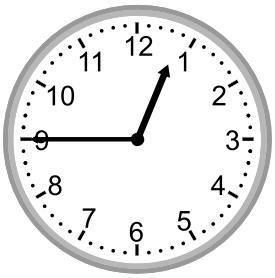

12:45

6.

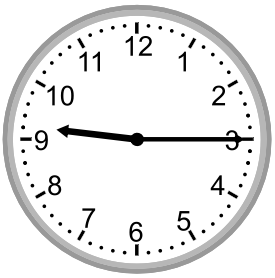

9:15

7.

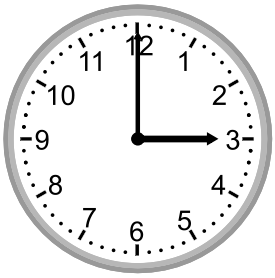

3:00

8.

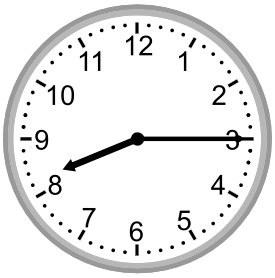

8:15

9.

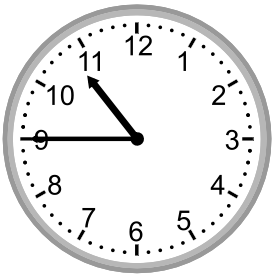

10:45

© www.k5learning.com